Topical Past Paper Questions Worksheets

IGCSE Mathematics (0580) Paper 2

[Short-answer questions]

Exam Series: May/June 2012 - May/June 2024

Format Type A:
Answers to all questions are provided as an appendix

EXAMINENT.COM
Eminent Exam Preparation Resources

Introduction

Each Topical Past Paper Questions Compilation contains a comprehensive collection of hundreds of questions and corresponding answer schemes, presented in worksheet format. The questions are carefully arranged according to their respective chapters and topics, which align with the latest IGCSE or AS/A Level subject content. Here are the key features of these resources:

1. The workbook covers a wide range of topics, which are organized according to the latest syllabus content for Cambridge IGCSE or AS/A Level exams.
2. Each topic includes numerous questions, allowing students to practice and reinforce their understanding of key concepts and skills.
3. The questions are accompanied by detailed answer schemes, which provide clear explanations and guidance for students to improve their performance.
4. The workbook's format is user-friendly, with worksheets that are easy to read and navigate.
5. This workbook is an ideal resource for students who want to familiarize themselves with the types of questions that may appear in their exams and to develop their problem-solving and analytical skills.

Overall, Topical Past Paper Questions Workbooks are a valuable tool for students preparing for IGCSE or AS/A level exams, providing them with the opportunity to practice and refine their knowledge and skills in a structured and comprehensive manner. To provide a clearer description of this book's specifications, here are some key details:

- Title: Cambridge IGCSE Mathematics (0580) Paper 2 Topical Past Papers
- Subtitle: Exam Practice Worksheets With Answer Scheme
- Examination board: Cambridge Assessment International Education (CAIE)
- Subject code: 0580
- Years covered: May/June 2012 - May/June 2024
- Paper: 2
- Number of pages: 1610
- Number of questions: 1958

WWW.EXAMINENT.COM
EXAMINENT
Eminent Exam Preparation Resources

WWW.EXAMINENT.COM
EXAMINENT
Eminent Exam Preparation Resources

Contents

1	Numbers	7
2	Algebra and graphs	231
3	Coordinate geometry	573
4	Geometry	617
5	Mensuration	757
6	Trigonometry	843
7	Vectors and transformations	943
8	Probability	1013
9	Statistics	1059
A	Answers	1135

WWW.EXAMINENT.COM
EXAMINENT
Eminent Exam Preparation Resources

WWW.EXAMINENT.COM
EXAMINENT
Eminent Exam Preparation Resources

Chapter 1

Numbers

1. 0580_m24_qp_22 Q: 1

A night bus runs from 21 50 to 05 18 the next day.

Work out the number of hours and minutes that the night bus runs.

..... h ..... min [1]

---

2. 0580_m24_qp_22 Q: 2

Calculate $\sqrt{5.76} + 2.8^3$.

..... [1]

WWW.EXAMINENT.COM
EXAMINENT
Eminent Exam Preparation Resources

3. 0580_m24_qp_22 Q: 11

Without using a calculator, work out $1\frac{1}{4} - \frac{5}{6}$.

You must show all your working and give your answer as a fraction in its simplest form.

..... [3]

---

4. 0580_m24_qp_22 Q: 14

A train, 1750 metres long, is travelling at 55 km/h.

Calculate how long it will take for the whole train to completely cross a bridge that is 480 metres long. Give your answer in seconds, correct to the nearest second.

..... s [3]

WWW.EXAMINENT.COM
EXAMINENT
Eminent Exam Preparation Resources

5.

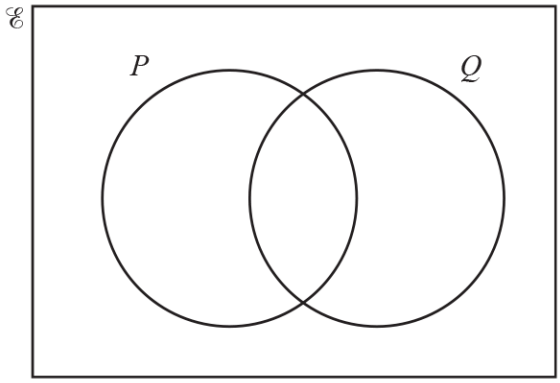

0580_m24_qp_22 Q: 16

x is an integer.

$\mathscr{E} = \{x : 1 \leqslant x \leqslant 10\}$
$P = \{x : x \text{ is an even number}\}$
$Q = \{x : x \text{ is a multiple of } 5\}$

Complete the Venn diagram. [2]

WWW.EXAMINENT.COM
EXAMINENT
Eminent Exam Preparation Resources

6. 0580_m24_qp_22 Q: 19

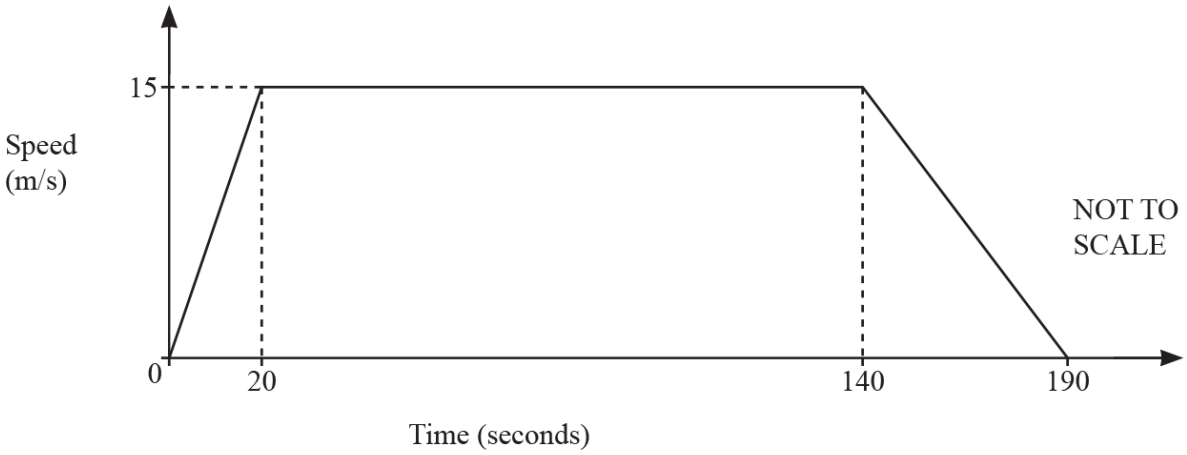

The speed–time graph shows information about a bus journey.

Calculate the total distance travelled by the bus.

..... m [3]

---

7. 0580_s24_qp_21 Q: 4

Find the greatest **odd** number that is a factor of 140 and a factor of 210.

..... [2]

WWW.EXAMINENT.COM
EXAMINENT
Eminent Exam Preparation Resources

8. 0580_s24_qp_21 Q: 5

Calculate.

(a) $\sqrt[3]{343} - \sqrt{40.96}$

..... [1]

(b) $(192 + 4 \times 16)^{1.25}$

..... [1]

---

9. 0580_s24_qp_21 Q: 9

The value of a car is \$8000.
Each year the value of the car decreases exponentially by 25%.

Calculate the value of this car after 3 years.

\$ ..... [2]

---

10. 0580_s24_qp_21 Q: 10

Amir invests \$1500 in an account.
The account pays compound interest at a rate of r % per year.
At the end of 8 years the value of his investment is \$1656.73 .

Find the value of r.

$r =$ ..... [3]

WWW.EXAMINENT.COM
EXAMINENT
Eminent Exam Preparation Resources

11. 0580_s24_qp_21 Q: 15

Write $0.1\dot{4}\dot{6}$ as a fraction in its simplest form.
You must show all your working.

..... [3]

---

12. 0580_s24_qp_21 Q: 16

(a)

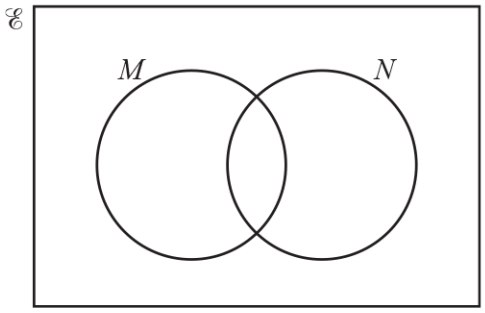

In the Venn diagram, shade the region $M' \cap N'$.

[1]

(b)

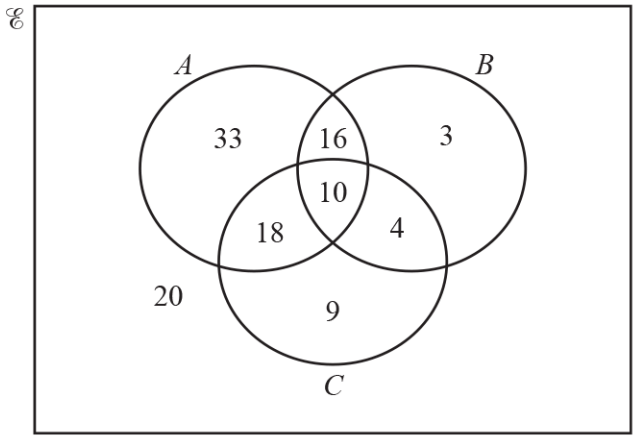

Find $n(B \cap (A' \cup C))$.

..... [1]

WWW.EXAMINENT.COM
EXAMINENT
Eminent Exam Preparation Resources

13. 0580_s24_qp_22 Q: 1

The temperature at midnight is $-4\,°C$.
The temperature at noon is $25\,°C$.

Work out the difference between these two temperatures.

..... °C [1]

---

14. 0580_s24_qp_22 Q: 2

A gardener charges \$6.55 for each hour he works plus a fixed charge of \$15.50 .

Calculate the total amount he charges when he works for 4 hours.

\$ ..... [2]

---

15. 0580_s24_qp_22 Q: 4

Jonah has \$750.
He spends $\frac{1}{4}$ of this money on travel and some of this money on food.
He now has \$437.50 .

Work out the fraction of the \$750 he spends on food.

..... [3]

WWW.EXAMINENT.COM
EXAMINENT
Eminent Exam Preparation Resources

16. 0580_s24_qp_22 Q: 5

The table shows part of a tram timetable.

Newpoint	Westhill
10 30	11 17
12 18	
13 30	14 17

All the trams take the same number of minutes to complete the journey from Newpoint to Westhill.

Complete the table.

[2]

---

17. 0580_s24_qp_22 Q: 6

Write 0.04628 correct to 2 significant figures.

..... [1]

---

18. 0580_s24_qp_22 Q: 7

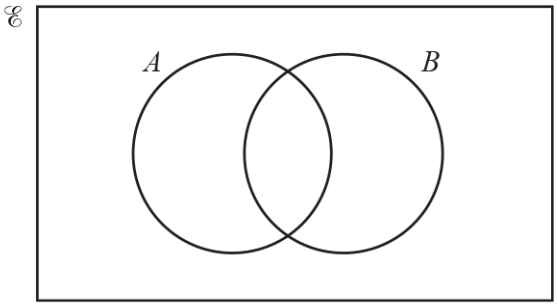

On the Venn diagram, shade the region $A \cup B$. [1]

---

19. 0580_s24_qp_22 Q: 8

Kai invests \$5000 in an account paying simple interest at a rate of r% per year.
At the end of 8 years, the value of his investment is \$5700.

Find the value of r.

$r =$ ..... [3]

WWW.EXAMINENT.COM
EXAMINENT
Eminent Exam Preparation Resources

20. 0580_s24_qp_22 Q: 10

Write 174 000 in standard form.

..... [1]

---

21. 0580_s24_qp_22 Q: 11

A company surveys 40 of its employees.
In the survey, 3 employees say they walk to work.
The company has a total of 1240 employees.

Find the expected number of employees in the company who walk to work.

..... [2]

---

22. 0580_s24_qp_22 Q: 13

Without using a calculator, work out $2\frac{1}{4} \div 1\frac{7}{8}$.

You must show all your working and give your answer as a mixed number in its simplest form.

..... [3]

WWW.EXAMINENT.COM
EXAMINENT
Eminent Exam Preparation Resources

23.

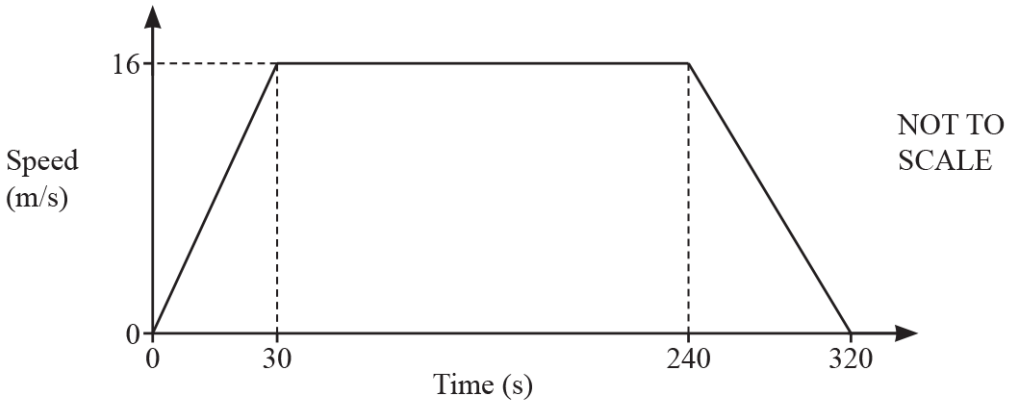

0580_s24_qp_22 Q: 16

The speed–time graph shows information about a car journey.

(a) Find the deceleration of the car between 240 and 320 seconds.

..... m/s^2 [1]

(b) Calculate the total distance the car travels during the 320 seconds.

..... m [3]

WWW.EXAMINENT.COM
EXAMINENT
Eminent Exam Preparation Resources

24.

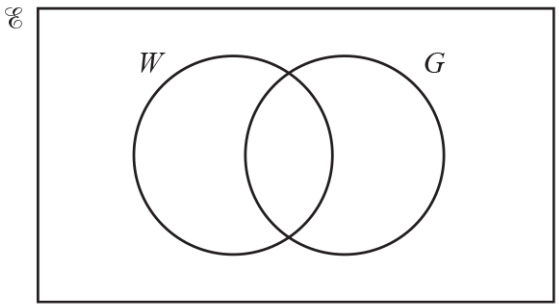

0580_s24_qp_22 Q: 17

W = {students who walk to school}
G = {students who wear glasses}

There are 20 students in a class.

- 8 walk to school
- 3 wear glasses and walk to school
- 2 do not wear glasses and do not walk to school.

Complete the Venn diagram.

[2]

---

25. 0580_s24_qp_23 Q: 1

Write the number two million two thousand and two in figures.

..... [1]

---

26. 0580_s24_qp_23 Q: 2

Put one pair of brackets into this calculation to make it correct.

$$5 - 4 \times 3 - 9 - 2 = 0$$

[1]

---

27. 0580_s24_qp_23 Q: 7

The scale of a map is 1 : 40 000.
On the map the distance between two villages is 37 cm.

Calculate the actual distance between the two villages.
Give your answer in kilometres.

..... km [2]

WWW.EXAMINENT.COM
EXAMINENT
Eminent Exam Preparation Resources

28. 0580_s24_qp_23 Q: 8

Without using a calculator, work out $\frac{3}{7} - \frac{1}{14}$.

You must show all your working and give your answer as a fraction in its simplest form.

..... [2]

---

29. 0580_s24_qp_23 Q: 13

(a)

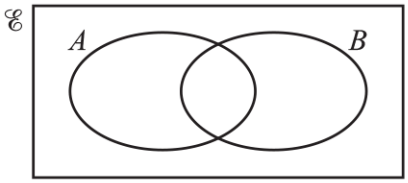

Shade the region $A \cup B'$. [1]

(b)

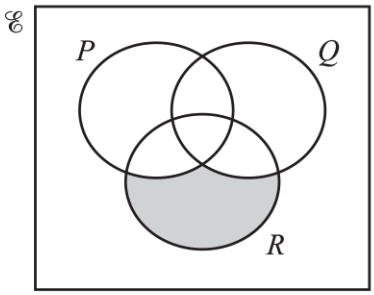

Use set notation to describe the shaded region.

..... [1]

WWW.EXAMINENT.COM
EXAMINENT
Eminent Exam Preparation Resources

30. 0580_s24_qp_23 Q: 17

Work out, giving each answer in standard form.

(a) $\left(2.1\times10^{101}\right)\times\left(8\times10^{101}\right)$

..... [2]

(b) $\left(2.1\times10^{101}\right)+\left(2.1\times10^{100}\right)$

..... [2]

---

31. 0580_s24_qp_23 Q: 21

Write the recurring decimal $0.4\dot{1}$ as a fraction in its simplest form.
You must show all your working.

..... [2]

WWW.EXAMINENT.COM
EXAMINENT
Eminent Exam Preparation Resources

32. 0580_m23_qp_22 Q: 1

12	15	27	29	91	93

From the list of numbers, write down

(a) a cube number

..... [1]

(b) a prime number.

..... [1]

---

33. 0580_m23_qp_22 Q: 3

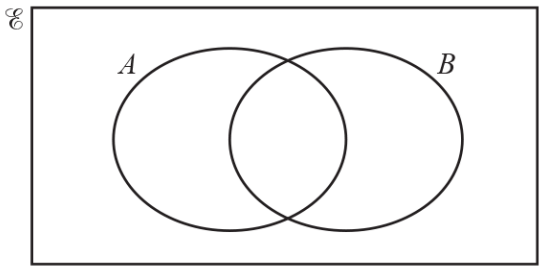

On the Venn diagram, shade the region $A \cap B$. [1]

---

34. 0580_m23_qp_22 Q: 6

Without using a calculator, work out $\frac{4}{7} \div 8$.

You must show all your working and give your answer as a fraction in its simplest form.

..... [2]

WWW.EXAMINENT.COM
EXAMINENT
Eminent Exam Preparation Resources

35. 0580_m23_qp_22 Q: 8

Calculate 0.3^2 .
Give your answer in standard form.

..... [2]

36. 0580_m23_qp_22 Q: 11

Find the highest common factor (HCF) of $12x^{12}$ and $16x^{16}$.

..... [2]

37. 0580_m23_qp_22 Q: 21

A car travels 14 km, correct to the nearest kilometre.
This takes 12 minutes, correct to the nearest minute.

Calculate the lower bound of the speed of the car.
Give your answer in kilometres per minute.

..... km/min [3]

WWW.EXAMINENT.COM
EXAMINENT
Eminent Exam Preparation Resources

38. 0580_s23_qp_21 Q: 2

A train journey starts at 21 43.
It takes 8 hours and 32 minutes.

Find the time the journey finishes.

..... [1]

---

39. 0580_s23_qp_21 Q: 4

By writing each number in the calculation correct to 1 significant figure, work out an estimate for the value of

$$\frac{6.7 \times 2.1}{18 - 5.9}.$$

You must show all your working.

..... [2]

---

40. 0580_s23_qp_21 Q: 7

The scale of a map is 1 : 125 000.
On a map, the length of an island is 9.4 cm.

Calculate the actual length of the island, giving your answer in kilometres.

..... km [2]

WWW.EXAMINENT.COM
EXAMINENT
Eminent Exam Preparation Resources

41. 0580_s23_qp_21 Q: 10

Without using a calculator, work out $2\frac{1}{7} \div \frac{5}{9}$.

You must show all your working and give your answer as a mixed number in its simplest form.

..... [3]

---

42. 0580_s23_qp_21 Q: 13

Anya invests \$6000 in an account that pays compound interest at a rate of r% per year.
At the end of 8 years, the account has earned \$621.70 in interest.

Calculate the value of r.

$r =$ ..... [3]

---

43. 0580_s23_qp_22 Q: 1

Find the temperature that is 8 °C colder than −5 °C.

..... °C [1]

WWW.EXAMINENT.COM
EXAMINENT
Eminent Exam Preparation Resources

Appendix A

Answers

1. 0580_m24_ms_22 Q: 1

Question	Answer	Marks	Partial Marks
	7h 28min	**1**	

compiled by examinent.com

2. 0580_m24_ms_22 Q: 2

	24.352	**1**	

compiled by examinent.com

3. 0580_m24_ms_22 Q: 11

Question	Answer	Marks	Partial Marks
	$\frac{5}{4}$ or $\frac{1}{4}+\frac{1}{6}$	**B1**	Correct method for dealing with mixed number Allow $\frac{5k}{4k}$
	$\frac{15}{12}$ and $\frac{10}{12}$	**M1**	Correct method to find common denominator e.g. $[1]\frac{3}{12}$ and $\frac{10}{12}$
	$\frac{5}{12}$ cao	**A1**	

compiled by examinent.com

WWW.EXAMINENT.COM
EXAMINENT
Eminent Exam Preparation Resources

4. 0580_m24_ms_22 Q: 14

	146 cao	**3**	**M2** for $\frac{1750+480}{55\times1000}\times60\times60$ oe or **M1** for distance = 1750 + 480 oe or $\frac{55\times1000}{60\times60}$ oe soi or correctly writing *their* whole number of seconds from a more accurate answer seen

compiled by examinent.com

5. 0580_m24_ms_22 Q: 16

	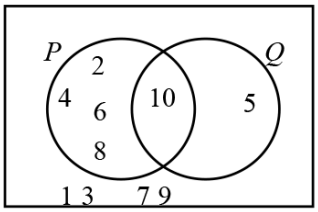	**2**	**B1** for two sections correct out of four

compiled by examinent.com

6. 0580_m24_ms_22 Q: 19

	2325	**3**	**M2** for correct method for total area e.g. $\frac{1}{2}\times15\times(190+120)$ or **M1** for correct method for one area e.g. $\frac{1}{2}\times20\times15$, (140 – 20) × 15 or $\frac{1}{2}\times(190-140)\times15$ oe

compiled by examinent.com

7. 0580_s24_ms_21 Q: 4

	35	**2**	**B1** for answer 5, 7 or 70 or **M1** for 2 × 2 × 5 × 7 and 2 × 3 × 5 × 7 or two correct factor trees or tables or 5 × 7 × *k* seen

compiled by examinent.com

WWW.EXAMINENT.COM
EXAMINENT
Eminent Exam Preparation Resources

8. 0580_s24_ms_21 Q: 5

(a)	0.6 or $\frac{3}{5}$	**1**	
(b)	1024	**1**	

compiled by examinent.com

9. 0580_s24_ms_21 Q: 9

	3375	**2**	**M1** for $8000\times\left(1-\frac{25}{100}\right)^3$ oe

compiled by examinent.com

10. 0580_s24_ms_21 Q: 10

	1.25 or 1.250…	**3**	**M2** for $\sqrt[8]{\frac{1656.73}{1500}}$ oe or **M1** for $1656.73 = 1500(k)^8$ oe for any k

compiled by examinent.com

11. 0580_s24_ms_21 Q: 15

	$146.\dot{4}\dot{6} - 1.\dot{4}\dot{6}$ oe	**M1**	
	$\frac{29}{198}$ cao	**A2**	**Al** for $\frac{145}{990}$ oe If M0 scored **SC1** for $\frac{k}{990}$ with insufficient working.

compiled by examinent.com

12. 0580_s24_ms_21 Q: 16

(a)	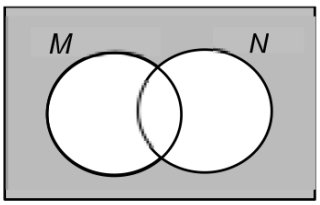	**1**	
(b)	17	**1**	

compiled by examinent.com

WWW.EXAMINENT.COM
EXAMINENT
Eminent Exam Preparation Resources

13. 0580_s24_ms_22 Q: 1

Question	Answer	Mark	Partial Marks
	29	**1**	

compiled by examinent.com

14. 0580_s24_ms_22 Q: 2

	41.7[0]	**2**	**M1** for $6.55 \times 4 + 15.5$

compiled by examinent.com

15. 0580_s24_ms_22 Q: 4

	$\frac{1}{6}$ or equivalent fraction	**3**	**B2** for $\frac{625}{750}$ oe or **M2** for $750 - \frac{750}{4} - 437.5$ oe or **M1** for $750 - \frac{750}{4}$ oe or $\frac{750}{4} + 437.5$ oe or $\frac{437.5}{750}$ oe

compiled by examinent.com

16. 0580_s24_ms_22 Q: 5

	13 05 or 1 05pm	**2**	**M1** for 47 [minutes]

compiled by examinent.com

17. 0580_s24_ms_22 Q: 6

	0.046 cao	**1**	

compiled by examinent.com

WWW.EXAMINENT.COM
EXAMINENT
Eminent Exam Preparation Resources

18. 0580_s24_ms_22 Q: 7

Question	Answer	Mark	Partial Marks
	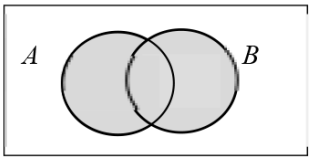	1	

compiled by examinent.com

19. 0580_s24_ms_22 Q: 8

	1.75	3	**M2** for $\frac{(5700-5000)[\times 100]}{5000\times 8}$ oe or $\frac{(5700-5000)\times 100}{5000[\times 8]}$ oe or **M1** for [5700 – 5000] $= \frac{5000\times 8\times r}{100}$ oe or **B1** for 87.5 or 0.14 or 1.14 If 0 scored **SC1** for answer 14.25

compiled by examinent.com

20. 0580_s24_ms_22 Q: 10

	1.74×10^5	1	

compiled by examinent.com

21. 0580_s24_ms_22 Q: 11

	93	2	**M1** for $\frac{3}{40}[\times 1240]$ oe or $\frac{1240}{40}[\times 3]$ oe or $\frac{40}{3}=\frac{1240}{x}$ oe

compiled by examinent.com

WWW.EXAMINENT.COM
EXAMINENT
Eminent Exam Preparation Resources

22. 0580_s24_ms_22 Q: 13

	$\frac{9}{4}\times\frac{8}{15}$ oe or $\frac{18}{8}\div\frac{15}{8}$ oe with common denominator	**M2**	**B1** for $\frac{9}{4}$ oe or $\frac{15}{8}$ oe or **M1** for $\frac{their\,9}{4}\times\frac{8}{their\,15}$ oe
	$1\frac{1}{5}$ cao	**A1**	dep on M2

compiled by examinent.com

23. 0580_s24_ms_22 Q: 16

(a)	0.2 oe	**1**	
(b)	4240	**3**	**M2** for $\frac{1}{2}\times(210+320)\times16$ oe or **M1** for one area correct

compiled by examinent.com

24. 0580_s24_ms_22 Q: 17

	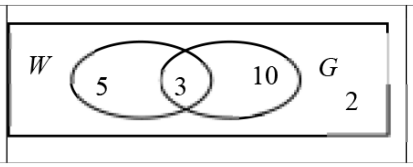	**2**	**B1** for 2 sections out of 4 correct

compiled by examinent.com

25. 0580_s24_ms_23 Q: 1

Question	Answer	Marks	Partial Marks
	2 002 002	**1**	

compiled by examinent.com

26. 0580_s24_ms_23 Q: 2

	$5-(4\times3-9)-2$	**1**	

compiled by examinent.com

WWW.EXAMINENT.COM
EXAMINENT
Eminent Exam Preparation Resources

27. 0580_s24_ms_23 Q: 7

	14.8	**2**	**M1** for 1 cm represents 0.4 km soi or **B1** for figs 148 as answer

compiled by examinent.com

28. 0580_s24_ms_23 Q: 8

	$\frac{6}{14}$ and $\frac{1}{14}$ oe	**M1**	Allow any correct denominator $14k$
	$\frac{5}{14}$ cao	**A1**	

compiled by examinent.com

29. 0580_s24_ms_23 Q: 13

Question	Answer	Marks	Partial Marks
(a)	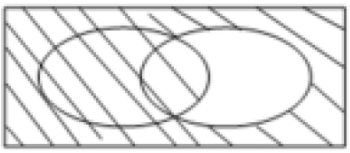	**1**	
(b)	$R \cap (P \cup Q)'$ or $R \cap P' \cap Q'$ oe	**1**	

compiled by examinent.com

30. 0580_s24_ms_23 Q: 17

(a)	1.68×10^{203}	**2**	**B1** for 16.8×10^{202}
(b)	2.31×10^{101}	**2**	**B1** for figs 231

compiled by examinent.com

31. 0580_s24_ms_23 Q: 21

	41.11...– 4.11... oe	**M1**	
	$\frac{37}{90}$ cao	**A1**	If **M0** scored **SC1** for answer $\frac{37}{90}$ with insufficient working.

compiled by examinent.com

WWW.EXAMINENT.COM
EXAMINENT
Eminent Exam Preparation Resources

32. 0580_m23_ms_22 Q: 1

Question	Answer	Marks	Partial Marks
1(a)	27	**1**	
1(b)	29	**1**	

compiled by examinent.com

33. 0580_m23_ms_22 Q: 3

3	Correct shading 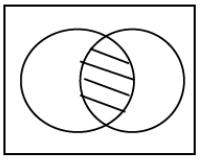	**1**	

compiled by examinent.com

34. 0580_m23_ms_22 Q: 6

6	$\frac{4}{7}\times\frac{1}{8}$ oe or $\frac{4}{7}\div\frac{56}{7}$ oe	**M1**	
	$\frac{1}{14}$ cao	**A1**	

compiled by examinent.com

35. 0580_m23_ms_22 Q: 8

Question	Answer	Marks	Partial Marks
8	9×10^{-2}	**2**	**B1** for 0.09 oe or **M1** for *their* decimal correctly converted to standard form if negative power

compiled by examinent.com

36. 0580_m23_ms_22 Q: 11

11	$4x^{12}$ final answer	**2**	**B1** for $4x^k$ or kx^{12} or for $4x^{12}$ seen then spoiled

compiled by examinent.com

WWW.EXAMINENT.COM
EXAMINENT
Eminent Exam Preparation Resources

37. 0580_m23_ms_22 Q: 21

21	1.08	**3**	**M2** for $\frac{13\text{ to }14}{12+0.5}$ oe or $\frac{14-0.5}{12\text{ to }13}$ oe or **M1** for 14 + 0.5 oe or 14 – 0.5 oe or 12 + 0.5 oe or 12 – 0.5 oe

compiled by examinent.com

38. 0580_s23_ms_21 Q: 2

Question	Answer	Marks	Partial Marks
	06 15 or 6:15 am	**1**	

compiled by examinent.com

39. 0580_s23_ms_21 Q: 4

Question	Answer	Marks	Partial Marks
	$\frac{7\times 2}{20-6}$	**M1**	
	1 nfww	**A1**	If 0 scored **SC1** for 3 correct roundings or for all correct but with any trailing zeros

compiled by examinent.com

40. 0580_s23_ms_21 Q: 7

Question	Answer	Marks	Partial Marks
	11.75	**2**	**M1** for $\frac{9.4\times 125000}{100\times 1000}$ oe or **B1** for figs 1175 or 1 cm : 1.25 km

compiled by examinent.com

41. 0580_s23_ms_21 Q: 10

Question	Answer	Marks	Partial Marks
	$\frac{15}{7}\times\frac{9}{5}$ oe or $\frac{135}{63}\div\frac{35}{63}$ oe with common denominator	**M2**	**B1** for $\frac{15}{7}$ oe or **M1** for $\frac{\textit{their}\,15}{7}\times\frac{9}{5}$ oe

WWW.EXAMINENT.COM
EXAMINENT
Eminent Exam Preparation Resources

Question	Answer	Marks	Partial Marks
	$3\frac{6}{7}$ cao	**A1**	

compiled by examinent.com

42. 0580_s23_ms_21 Q: 13

Question	Answer	Marks	Partial Marks
	1.24[0…]	**3**	**M2** $\sqrt[8]{\frac{6000+621.70}{6000}}$ oe or **M1** for $6000+621.70=6000(k)^8$ oe

compiled by examinent.com

43. 0580_s23_ms_22 Q: 1

Question	Answer	Marks	Partial Marks
	–13	**1**	

compiled by examinent.com

44. 0580_s23_ms_22 Q: 2

Question	Answer	Marks	Partial Marks
	108	**2**	**B1** for 47 or 61 identified

compiled by examinent.com

45. 0580_s23_ms_22 Q: 4

Question	Answer	Marks	Partial Marks
	8.75	**2**	**M1** for $\frac{3.5\times250000}{100\times1000}$ oe or **B1** for figs 875 or 1 cm : 2.5 km

compiled by examinent.com

WWW.EXAMINENT.COM
EXAMINENT
Eminent Exam Preparation Resources

To access the full eBook and explore more content, visit:
www.examinent.com